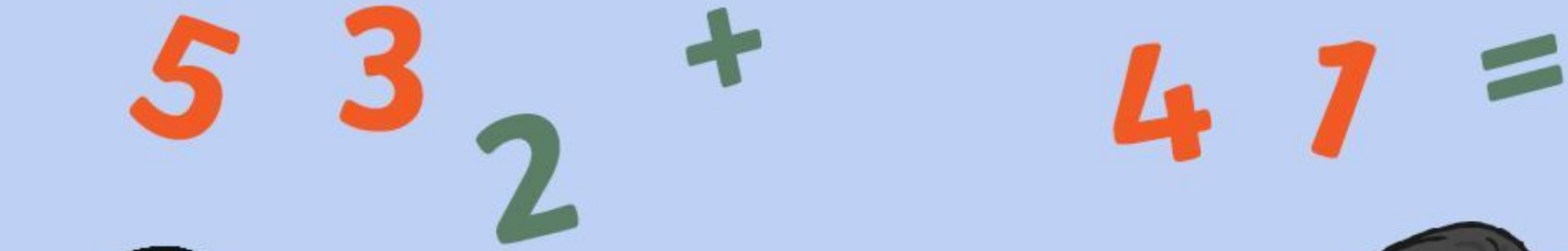

Problem Solving

Week 5 - One a Day

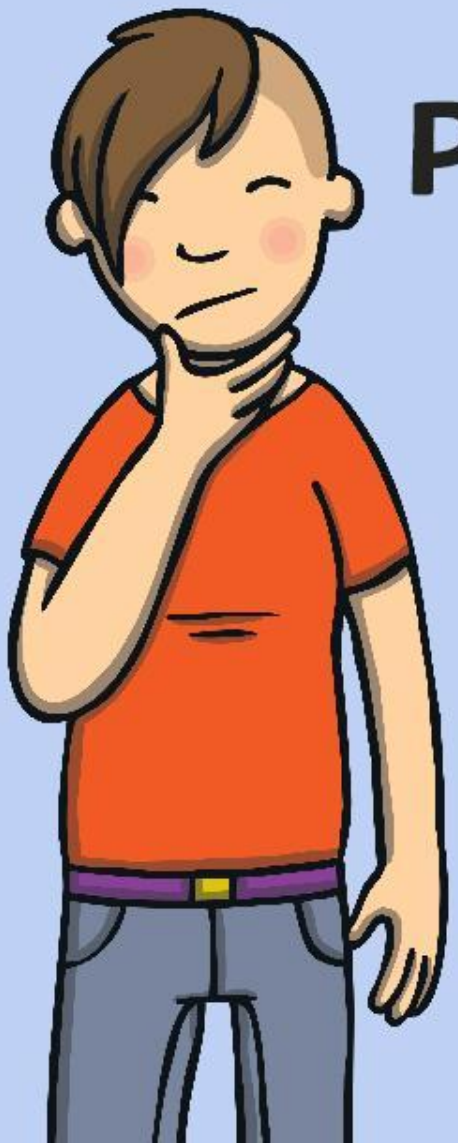

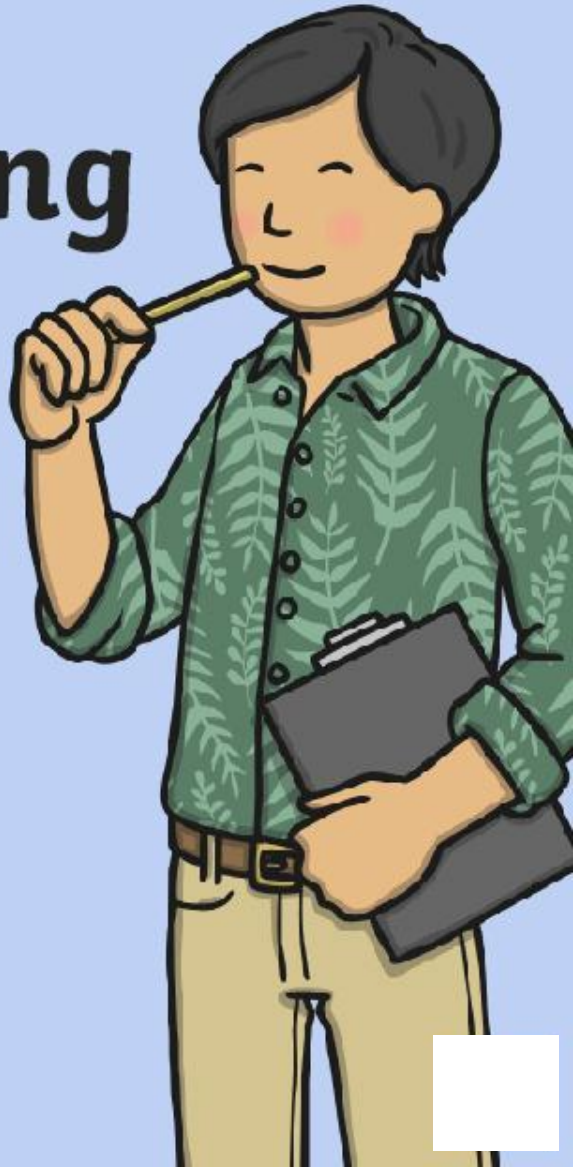

REGENT STUDIES

Focused education on life's walk!

www.regentstudies.com

Monday

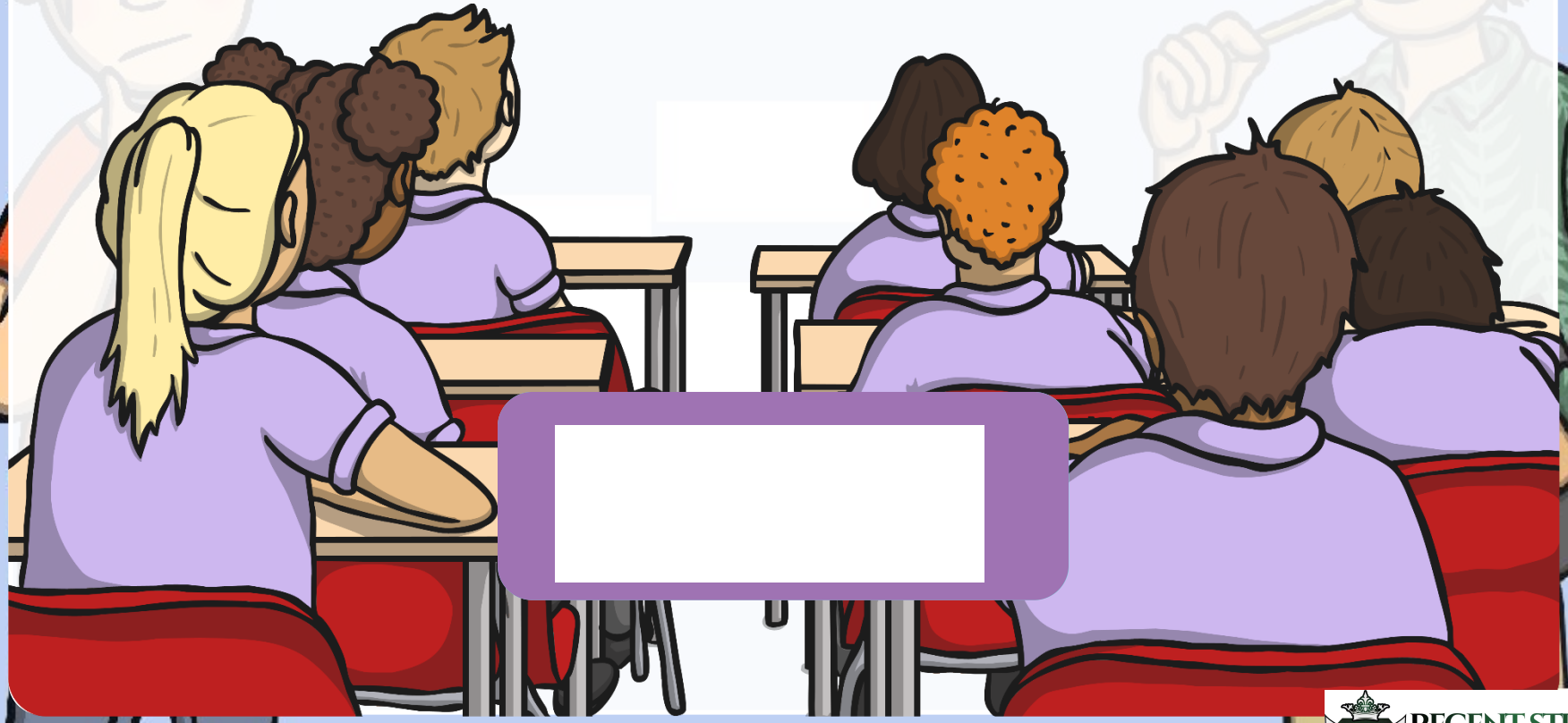

Miss Murphy has 30 students in her class. 16 of them are boys. How many girls are in the class?

REGENT STUDIES
Focused education on life's walk!
www.regentstudies.com

Tuesday

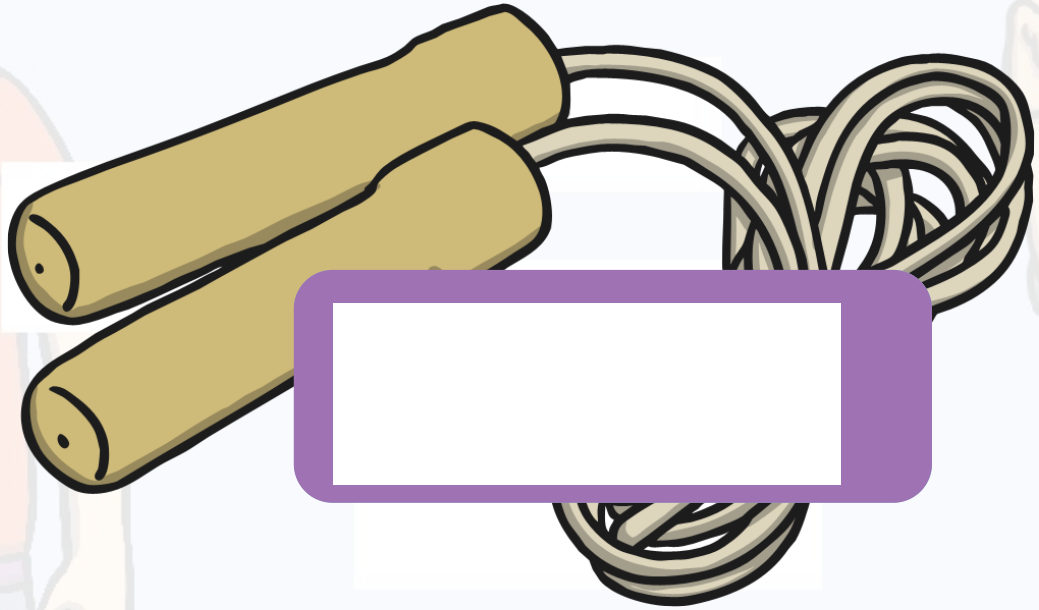

Mary was skipping and jumped 35 times in a row. Her friend jumped 19 times. How many times did they jump in all?

REGENT STUDIES
Focused education on life's walk!
www.regentstudies.com

Wednesday

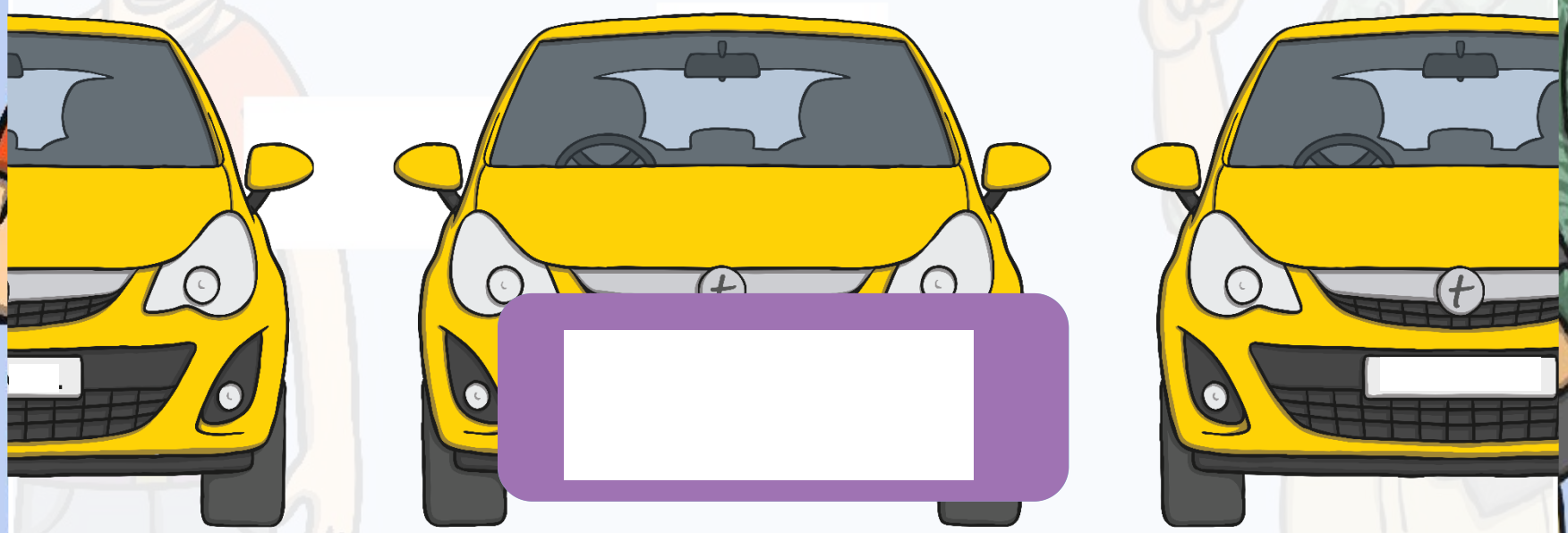

Larry sold a $\frac{1}{4}$ of the cars in his shop. He had 30 cars left. How many cars did he have before he sold any?

REGENT STUDIES
Focused education on life's walk!
www.regentstudies.com

Thursday

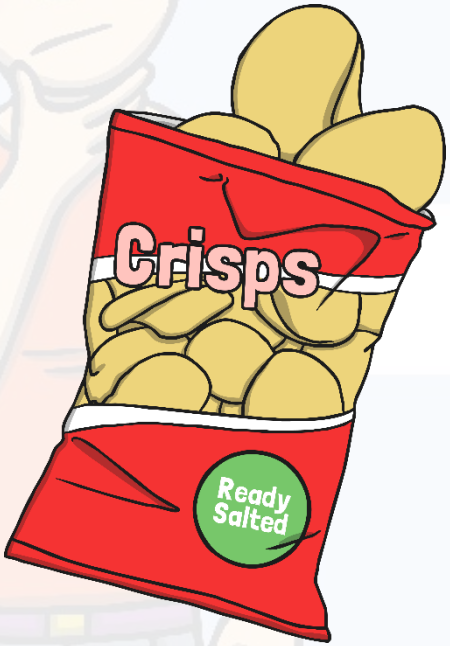

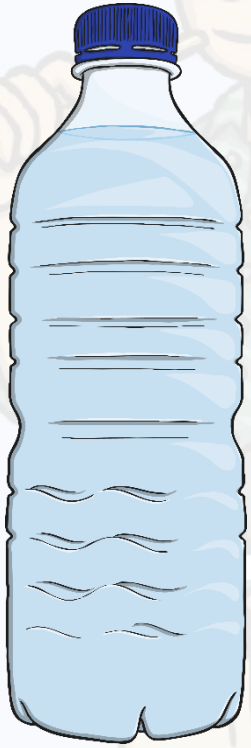

Kieran had €2. He bought crisps for 59¢ and a bottle of water for €1. How much change did he get?

REGENT STUDIES
Focused education on life's walk!
www.regentstudies.com

Thursday

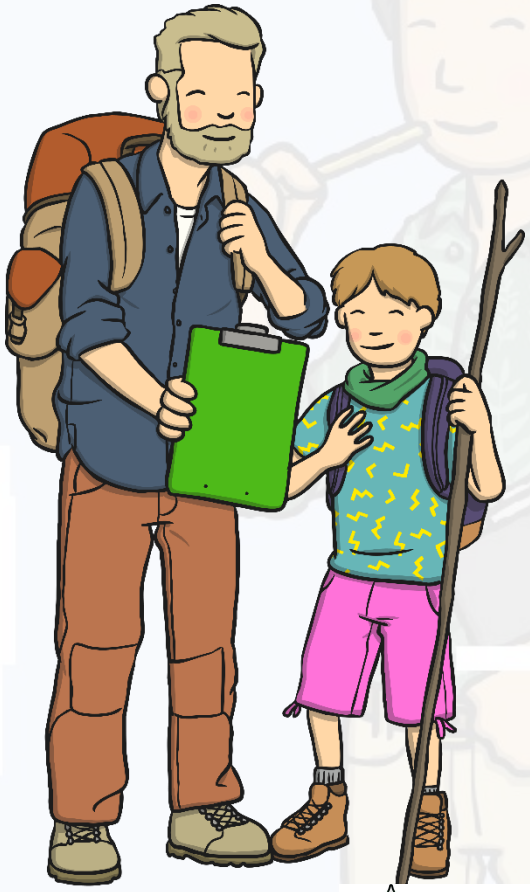

Bob is 180cm tall. His son Rob is half his height. What height is Rob?

REGENT STUDIES
Focused education on life's walk!
www.regentstudies.com

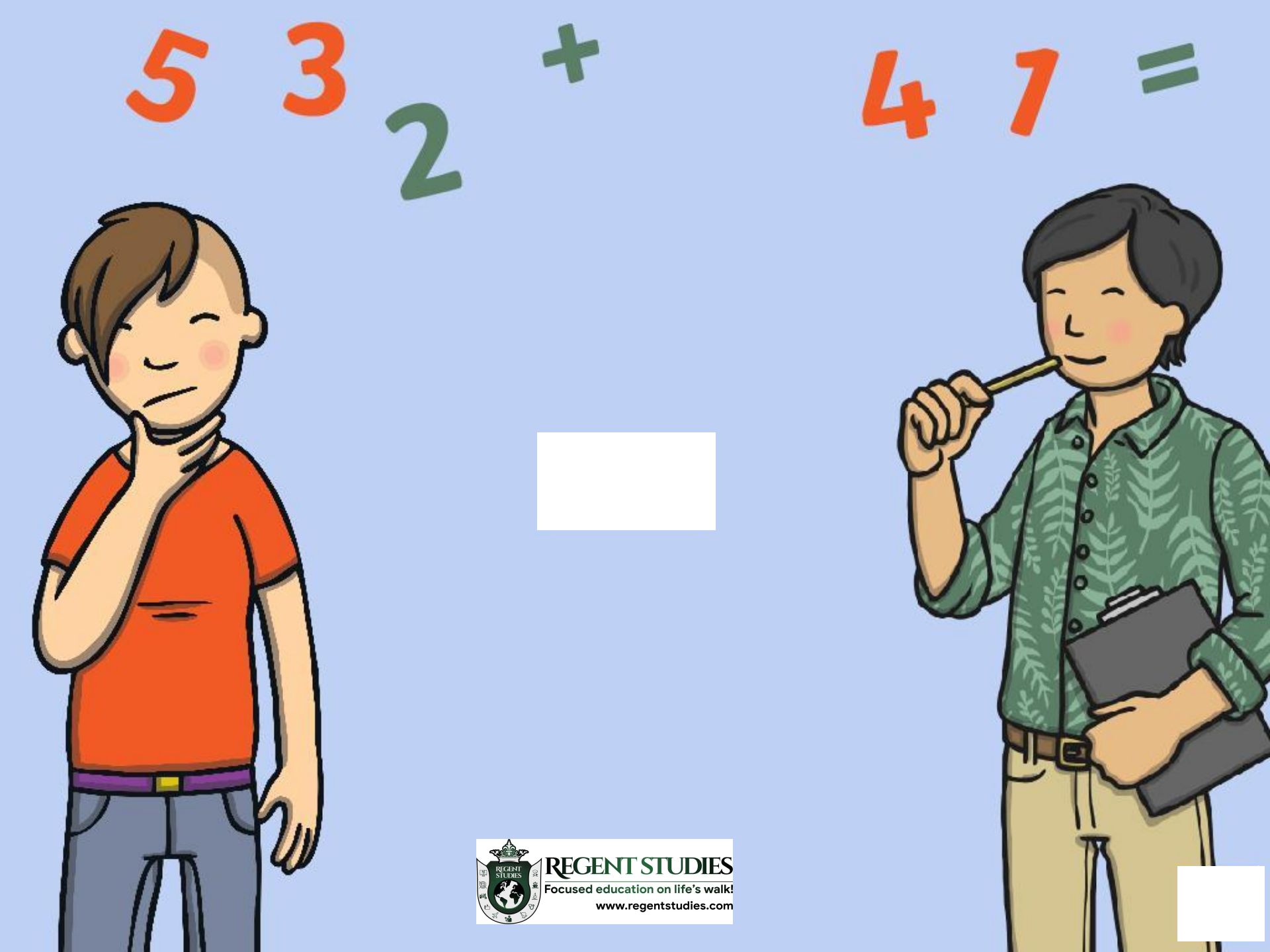
5 3 2 + 4 1 =
REGENT STUDIES
Focused education on life's walk!
www.regentstudies.com